LI: Find number bonds to 20.

1.

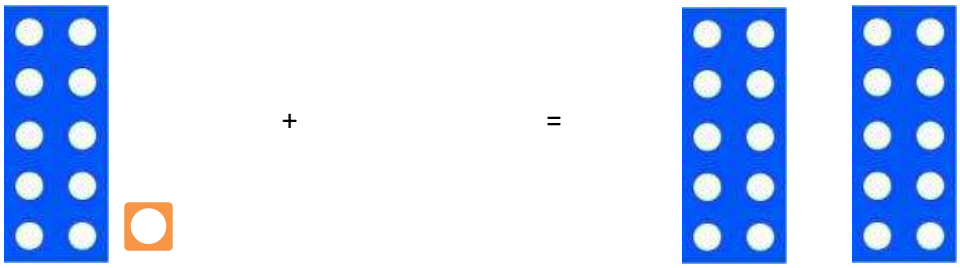

11 + __ = 20

2.

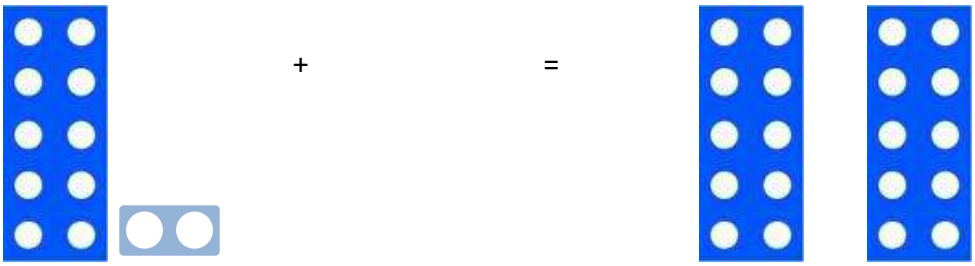

12 + __ = 20

3.

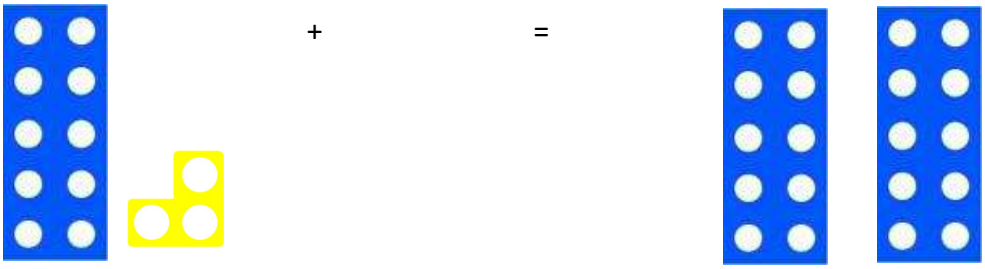

13 + __ = 20

4.

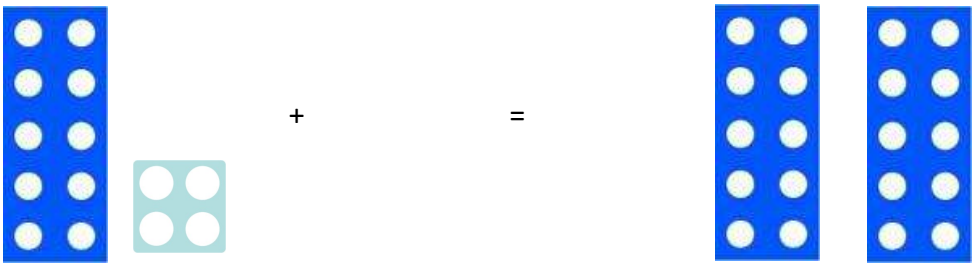

14 + __ = 20

5.

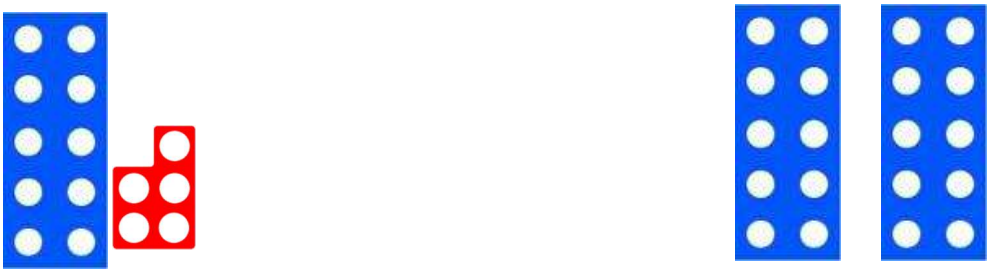

15 + __ = 20